Name _____

Motion Energy

Phenomenon

Ball rolling down a hill at three different positions on the the hill.

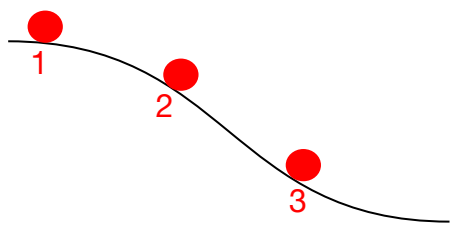

MOTION LINE KEY

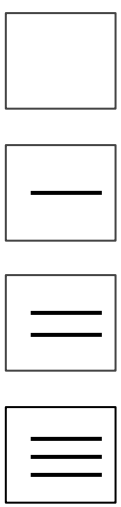

No Motion

Slow

Medium

Fast

Speed of an Object

Energy of an Object

Position 1

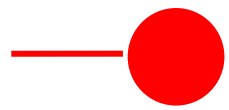

Slow

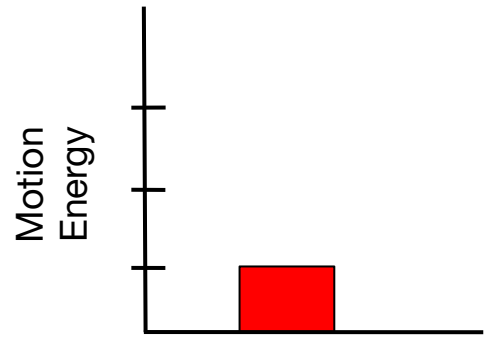

Position 2

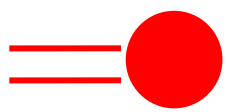

Medium

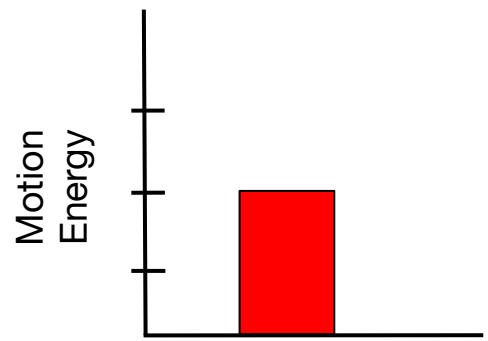

Position 3

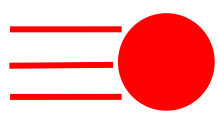

Fast

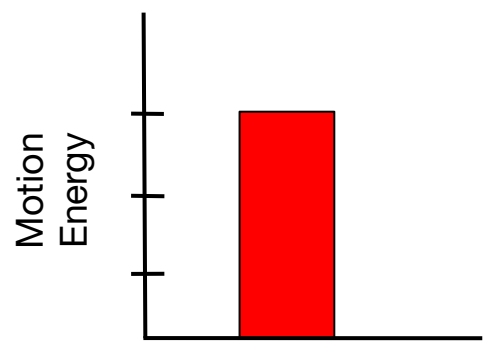

 CC BY-NC-SA 4.0